26A

Prénom .....

Date .....

Maths au CP
Nombres et calculs

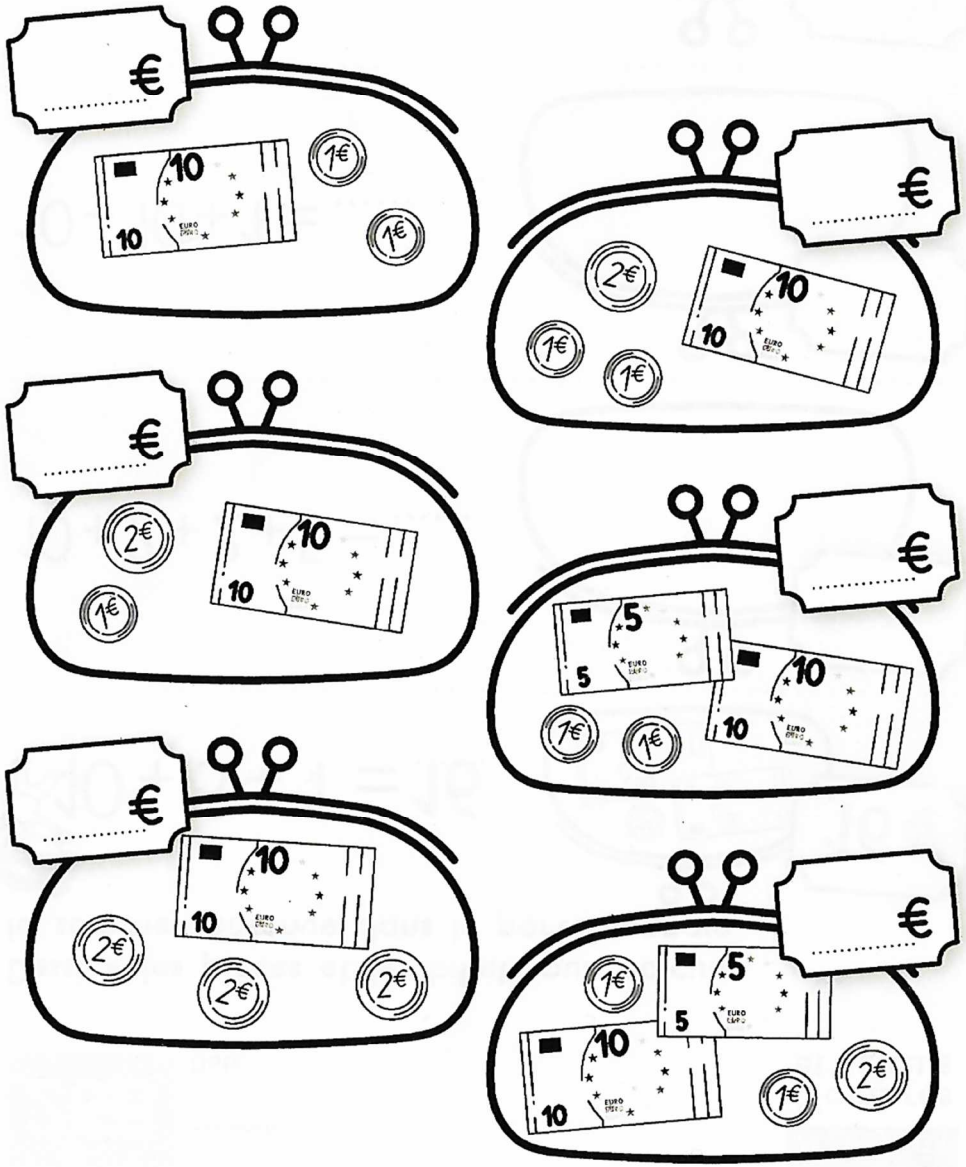

Écris la somme contenue dans chaque portemonnaie.

26B

Prénom .....

Date .....

Maths au CP
Nombres et calculs

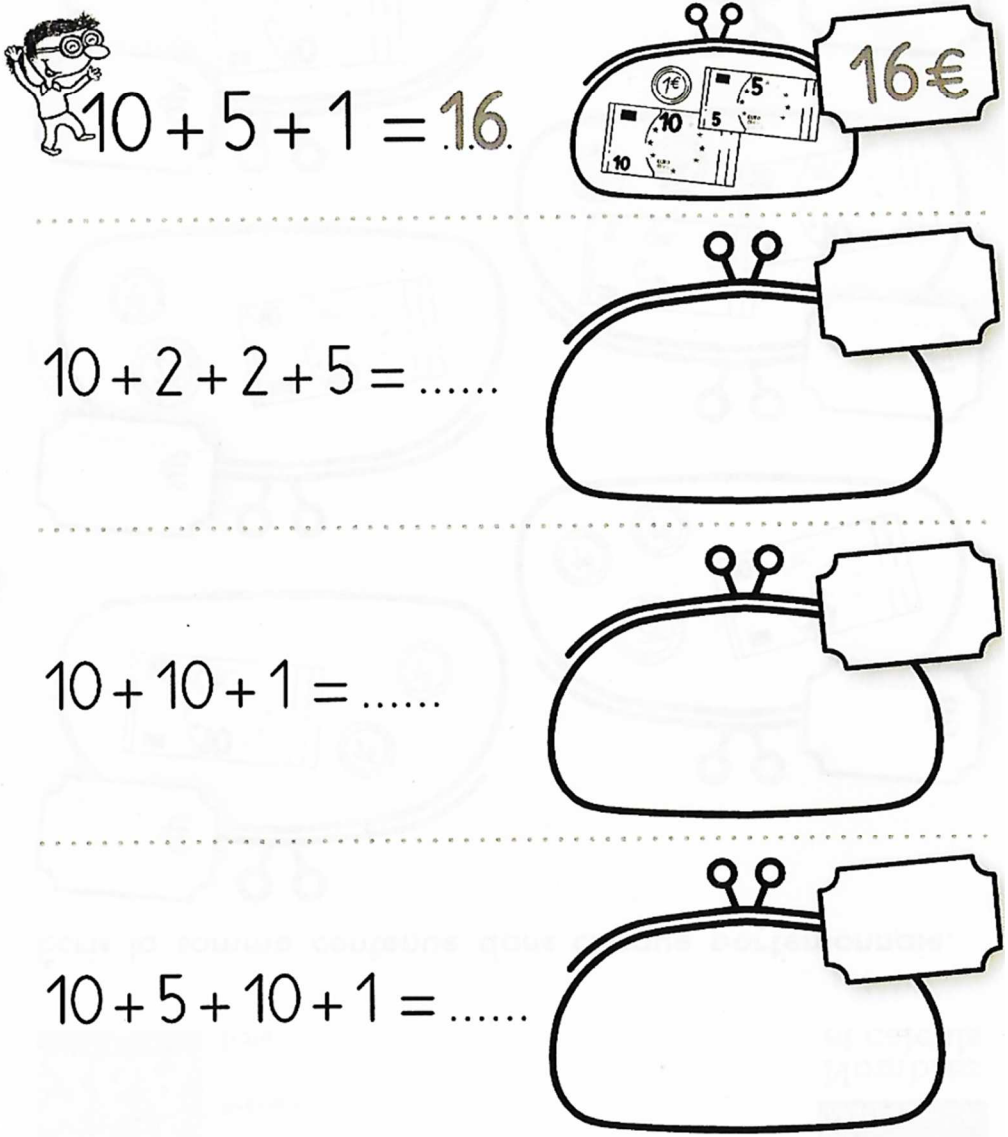

Dessine les pièces et les billets puis calcule la somme contenue dans le portemonnaie.